The Staff

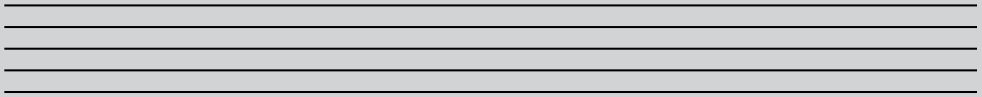

Music is placed on five lines, called the ***staff***

The ***staff*** can also be called the ***stave***

Draw five lines to make a staff neatly with a ruler:

Music notes are placed either on the lines, or in the spaces:

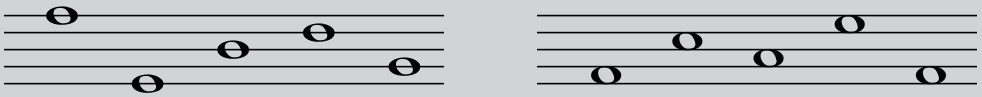

Music notes are not circular, they are shaped like ovals on their sides

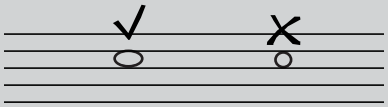

When drawing notes on a line, their centre goes right through the middle of the line, and no more than half the way through the space above and below.

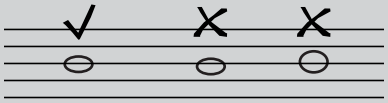

Space notes need to touch the lines above and below, but not go over them

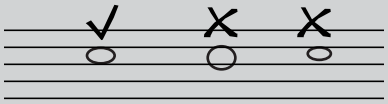

Draw music notes on the lines on this staff:

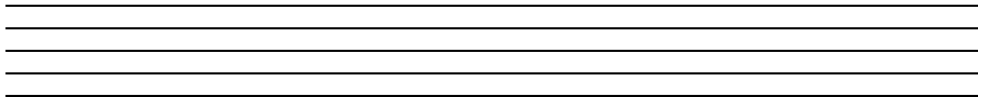

Draw music notes in the spaces on this staff:

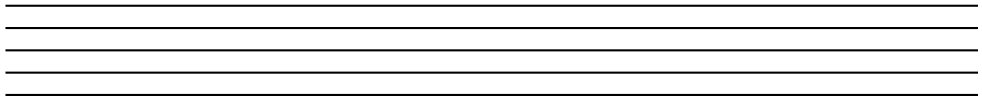

Complete this sentence:

The _____ which can be called a _____ has _____ lines and _____ spaces.

Reproducible if current license for this product is owned at funmusicco.com
© 2010 The Fun Music Company Pty Ltd

Measures and Barlines

To make it easier to read, music is structured into ***measures***.
measures can also be called ***bars***.

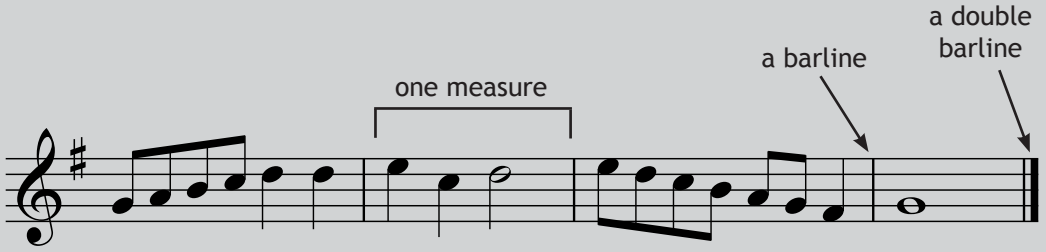

Barlines divide the music into measures,
and when a piece of music is complete, a ***double barline*** is used.

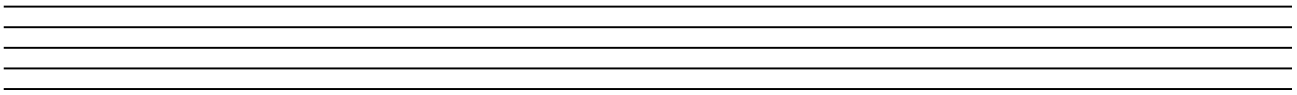

Practise drawing some barlines onto this staff:

Draw a double barline to complete this piece of music:

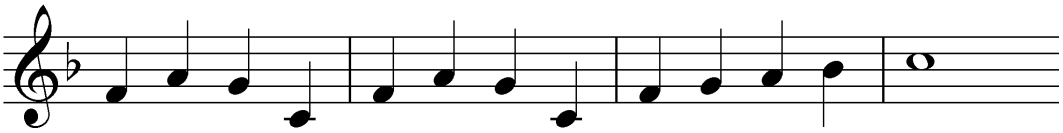

When music is of indefinite pitch, it can be presented on a single line rhythm staff like this:

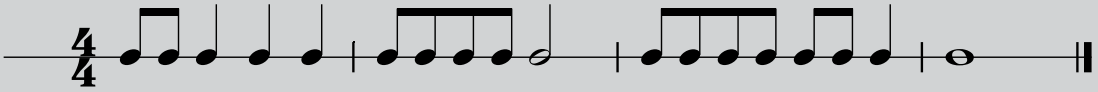

Draw a single line rhythm staff using a ruler, and draw a double barline at the end:

Complete this sentence:

Music is divided into _____ which can also be called _____ .

Dividing them into these measures are _____, and at the end of the piece a _____

_____ is used.

Reproducible if current license for this product is owned at funmusicco.com
© 2010 The Fun Music Company Pty Ltd

Dynamic Terms and Signs

Dynamics are indications of how loud or soft the music should be played

f* = *forte = loud
p* = *piano = soft
m* = *mezzo = moderately
ff* = *fortissimo = very loud

What does the term ***mezzo forte*** mean? _____

What does the term ***mezzo piano*** mean? _____

What does ***pianissimo*** mean? _____

= ***crescendo*** = gradually becoming louder
= ***decrescendo*** or ***diminuendo*** = gradually becoming softer

Order the following from softest to loudest:

mf - pp - p - f - ff - mp

_____

Accents

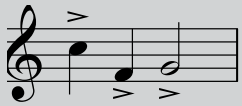

Accents mean to play these notes more stongly than the others

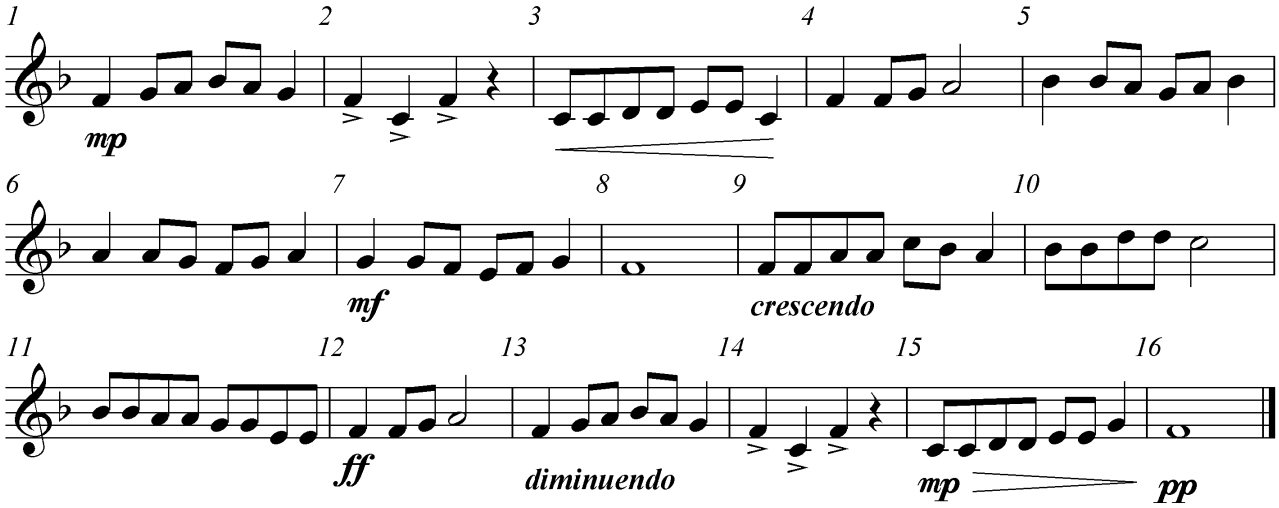

How loud should the opening of the piece be played? _____

What does the sign under the notes in measure 3 mean? _____

What do the signs under the notes in measure 2 mean? _____

Add a mark in measure 4 to indicate that the notes should be played moderately loud

Add a mark in measure 5 to indicate that the notes should be played very soft

Add a symbol in measure 6 to show those notes getting louder over the whole measure

What does the word under the notes in measure 9 mean? _____

What does the word under the notes in measure 13 mean? _____

How loud should the last note be played? _____

Reproducible if current license for this product is owned at funmusicco.com
© 2010 The Fun Music Company Pty Ltd

Code breaking

with music symbols representing letters

Level 1 Sheet 1

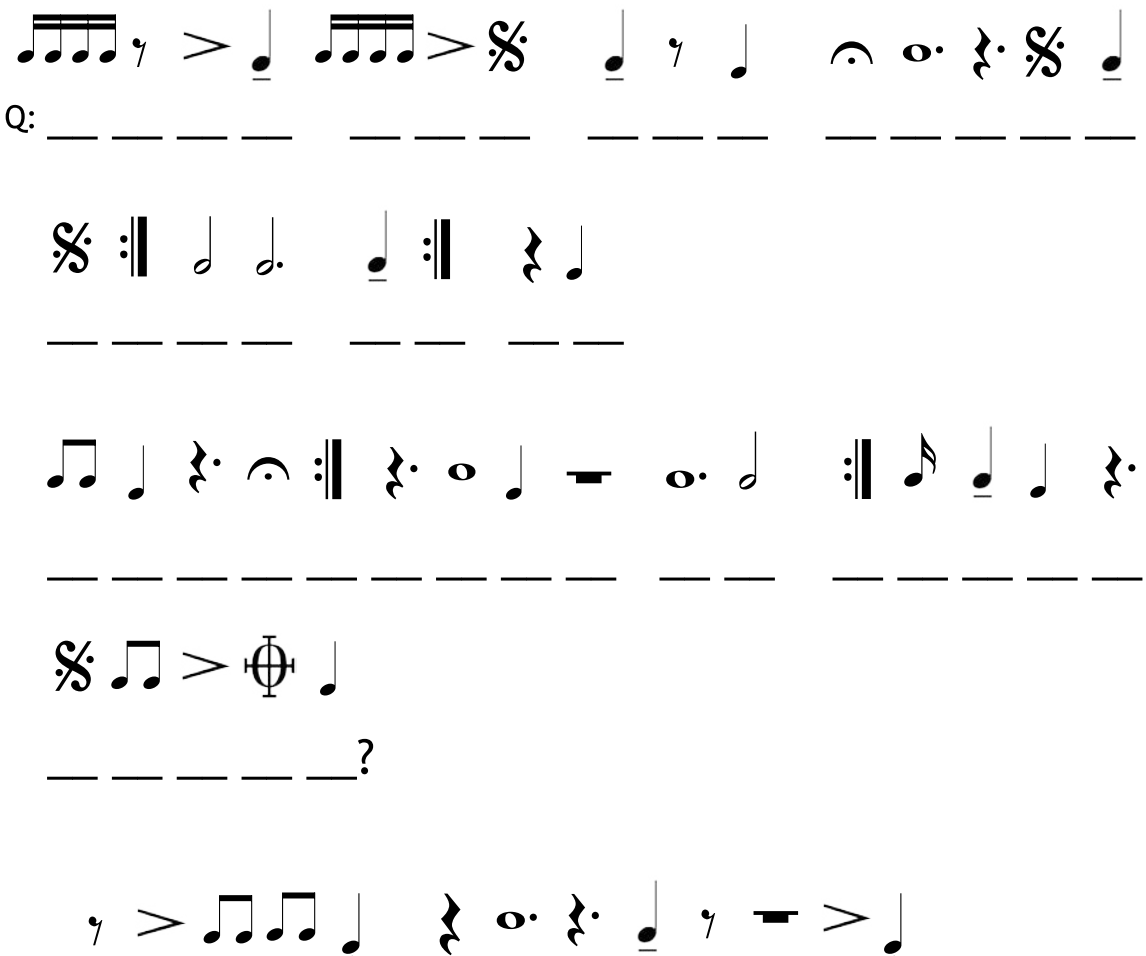

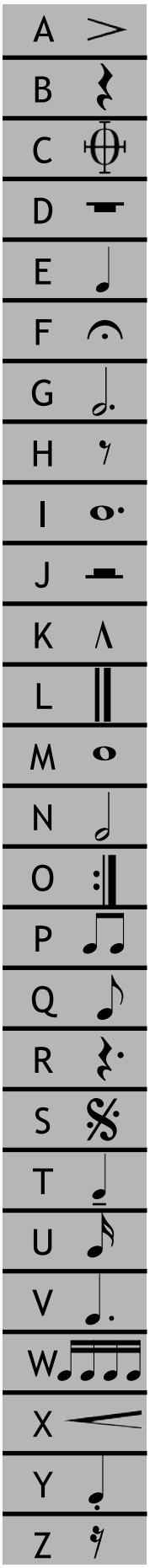

Decode the music trivia question and answer, using the key at right ➜

© 2008 Fun Music Company

The Treble Clef

The treble clef began as a stylised letter “g”, and it is used to show where G is on the staff.

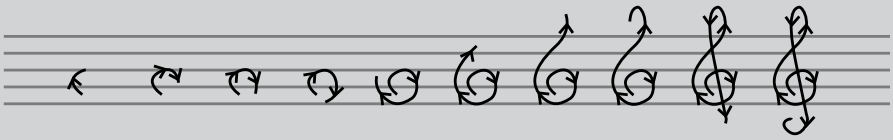

To draw it start on the second line of the staff (the G line)
And continue like this:

Trace the treble clefs onto the staff:

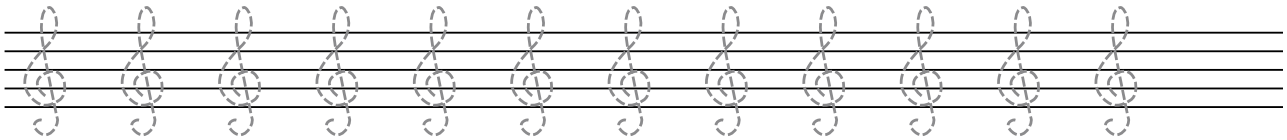

Draw 10 treble clefs on the staff below:

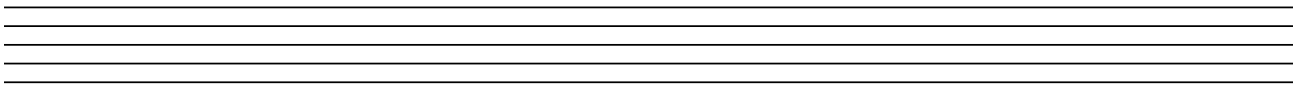

Circle the correctly written treble clefs:

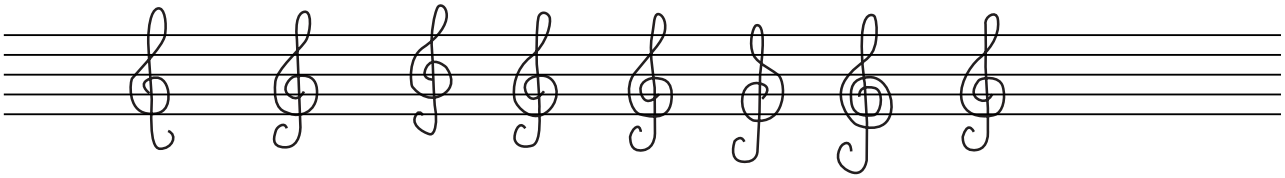

The treble clef is also known as the ___ clef.

Why do you think it has this name?

_____

_____

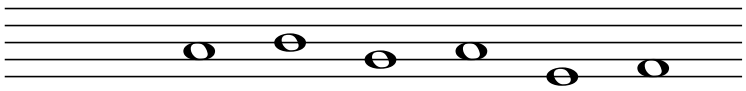

Place a treble clef before the music notes in the correct place:

Reproducible if current license for this product is owned at funmusicco.com
© 2010 The Fun Music Company Pty Ltd

Notes in the Treble Clef

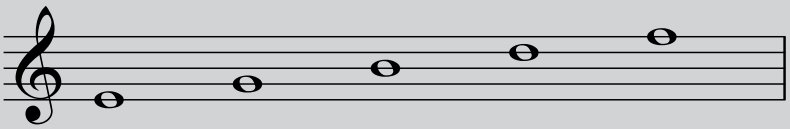

You can use a rhyme to remember notes on the lines:

E_____ G_____ B_____ D_____ F_____

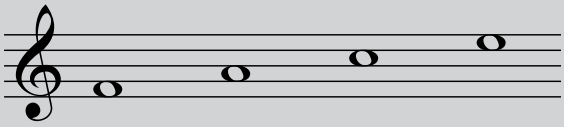

And remember a word for the space notes:

F A C E

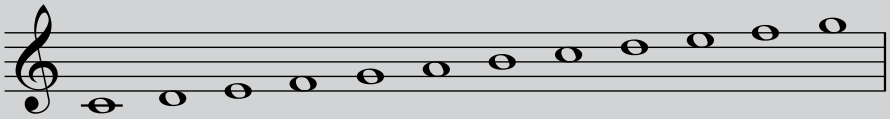

Alternatively, you can simply count up from a note that you know:

C D E F G A B C D E F G

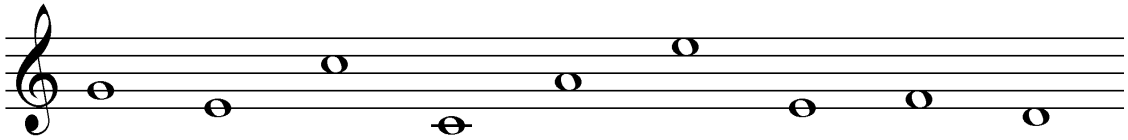

Name these notes:

___ ___ ___ ___ ___ ___ ___ ___ ___

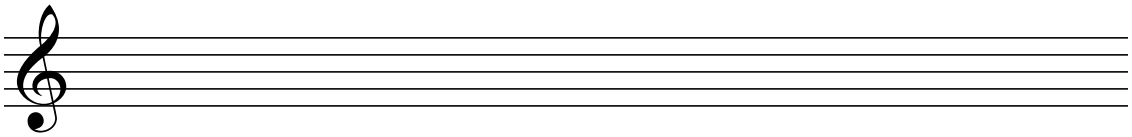

Draw these notes:

D A E G B C F

Decode the following “music words”:

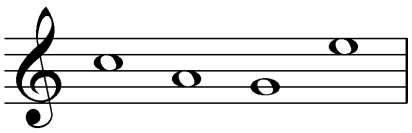

___ ___ ___ ___

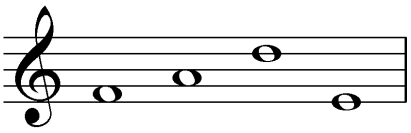

___ ___ ___ ___

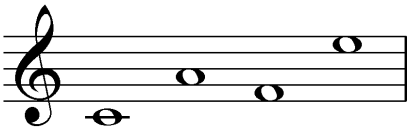

___ ___ ___ ___

Reproducible if current license for this product is owned at funmusicco.com
© 2010 The Fun Music Company Pty Ltd

Whole Notes, Half Notes and Quarter Notes

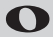

The **whole note** has four counts in commonly used time signatures

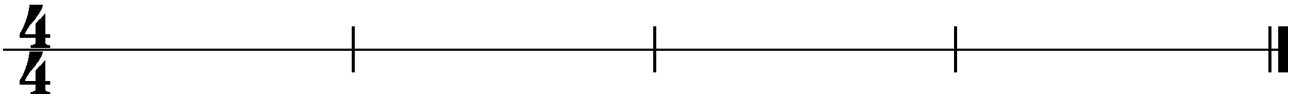

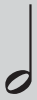

Draw a whole note in each measure below:

The **Half Note** has two counts in commonly used time signatures

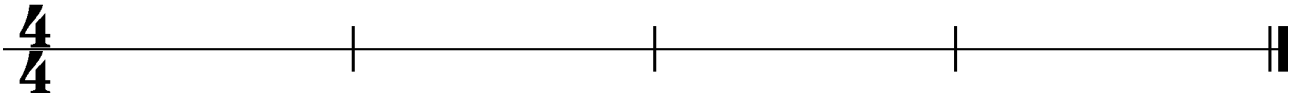

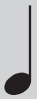

Draw two Half Notes in each measure below:

The **Quarter Note** has one count in commonly used time signatures

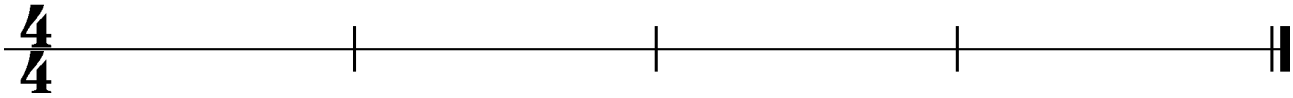

Fill each measure below with four quarter notes:

Under each * complete each of these rhythms with either a quarter note, a half note or a whole note:

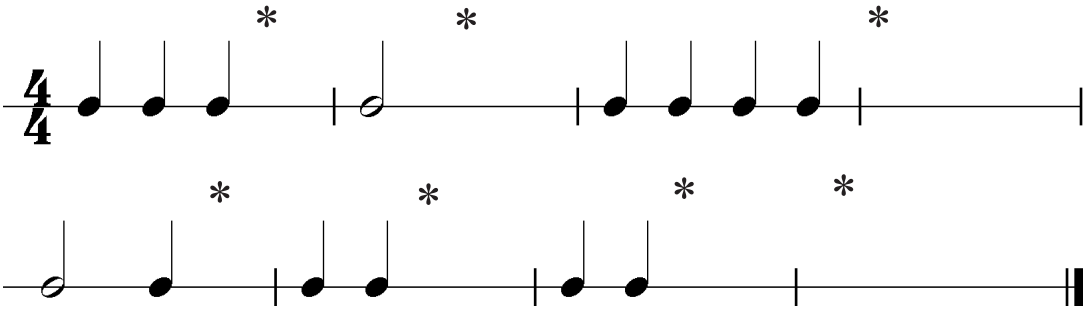

Complete the “beat tree”:

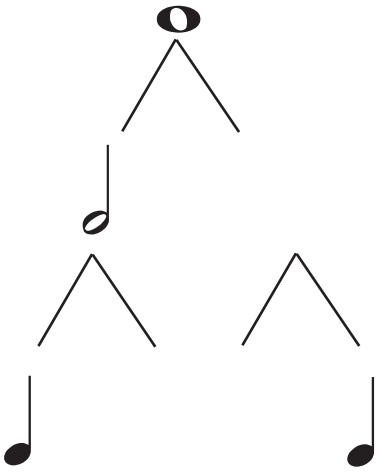

Reproducible if current license for this product is owned at funmusicco.com
© 2010 The Fun Music Company Pty Ltd

TREASURE ISLAND CLUES RHYTHM LEVEL 1

Use the beat sums and the note/directions to find the letters (on the TreasureLetter sheet - start from level 1 skull marker) that spell the answer to your musical trivia question:

WHICH FAMOUS JAZZ CLARINET PLAYER IS WELL-KNOWN BY HIS CHILDHOOD NICKNAME ?

(fill in your answer at bottom of this page)

ADD (OR SUBTRACT!) THE CROTCHET/QUARTER NOTE BEATS. WRITE THE NUMBER IN THE BOX

Write in beat count

1 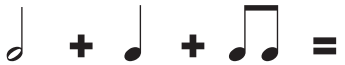

2 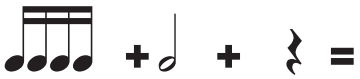

3 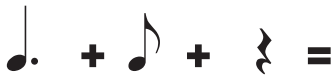

4 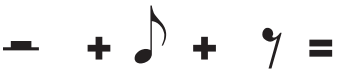

5 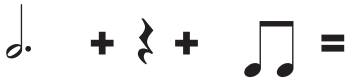

6 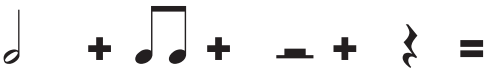

7 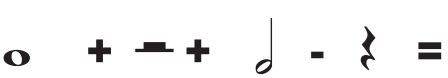

8 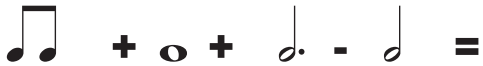

put with directional clue below to get letter from Treasure Letter sheet

NAME THE NOTE (CHECK THE CLEF!)

Use the Note✦ Direction Finder box at right to convert to a direction for the TreasureLetter sheet

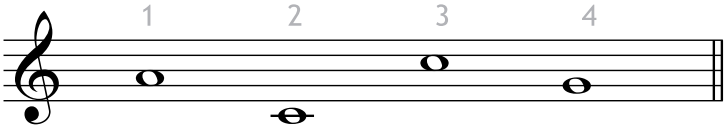

Write in note and direction

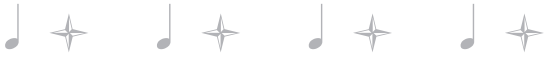

put with beat count clue above to get letter from Treasure Letter sheet

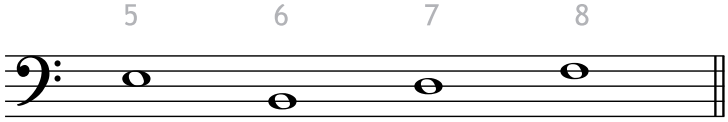

Write in note and direction

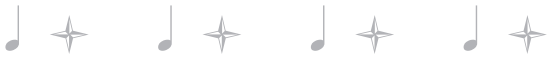

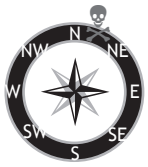

NOTE ✦ DIRECTION FINDER

Note	Direction
A	N (North)
B	NE (North East)
C	E (East)
D	SE (South-East)
E	S (South)
F	SW (South-West)
G	W (West)
middle C	NW (North West)

WHICH FAMOUS JAZZ CLARINET PLAYER IS WELL-KNOWN BY HIS CHILDHOOD NICKNAME MEANING "FRIEND" OR "MATE"?

1	2	3	4	5	6	7	8
___	C ___	___	___	___	___	___	___

©2007 Fun Music Company

This works with Treasure Island Letters Rhythm sheet

TREASURE ISLAND LETTERS RHYTHM LEVELS 1 TO 4

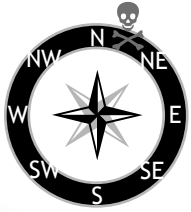

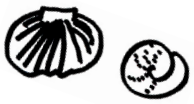

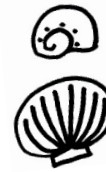

Use your music clues to get a direction and a distance. Start from your level skull, clue by clue find the letters for your answer.
There is space on your clue sheet to write it in. This sheet is reusable.

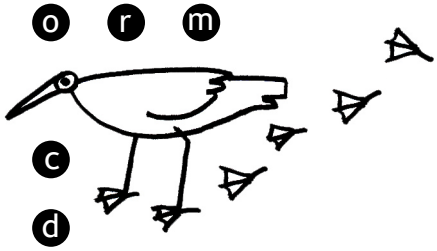

	x	c	w	s	r	a	c	w	p	t	j	i	t	
r	c	t	j	a	k	b	t	j	y	n	p	b	s	r
v	t	k	r	s	u	a	u	n	g	a	v	i	a	k
s	u	t	a	n	m	b	w	x	k	m	b	z	s	u
w	z	s	z	b	c	r	t	d	r	n	p	x	d	t
	k	m	j	r	r	k	s	u	start level 2	w	r	e	b	i
j	b	u	r	w	c	start level 1	s	b	e	b	o	w	r	w
t	d	n	d	o	c	y	z	r	t	s	p	a	k	d
v	u	q	u	k	t	g	r	b	u	a	r	f	d	m
s	b	x	b	c	w	x	q	r	t	j	c	z	a	n
w	r	v	r	t	j	r	a	k	n	p	b	o	v	w
j	t	i	t	u	n	b	s	u	n	r	a	v	b	c
k	s	b	c	w	x	r	b	t	d	u	m	b	p	e
a	m	r	i	j	r	a	r	o	u	k	n	p	l	d
w	c	n	c	b	w	z	t	s	b	c	w	r	a	v
o	t	k	a	r	start level 3	j	l	d	w	a	b	k	m	q
t	d	w	g	a	s	q	e	t	z	start level 4	p	a	o	x
s	u	j	t	s	b	c	w	r	c	v	r	i	k	n
e	t	z	c	w	r	t	j	e	d	u	o	n	e	e
c	w	r	b	j	t	d	w	r	a	b	r	v	z	y
a	j	t	d	e	s	u	b	f	i	u	o	r	m	
g	u	j	o	z	m	c	w	r	a	r				
	c	w	r	k	s	t	e	t	z	b	c			
	d	c	i	r	w	c	k	r	n	k	d			
		t	j	v	r	f	j	v	z	t	z	u	o	

©2007 Fun Music Company

This TreasureLetters sheet works with Treasure Island Clues, Ryhthm Levels 1 to 4